YEAR 2

Name: _____

2D SHAPES

- 2D shapes are flat.
- Shapes have sides and corners (vertices).
- Look at each shape. Write its name. Count the sides and corners.

Shape	Name of Shape	How many sides?	How many corners?
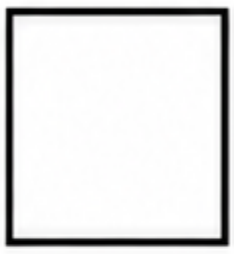	_____		
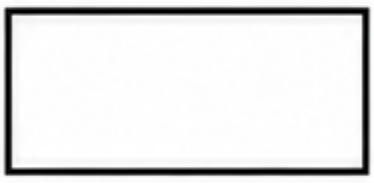	_____		
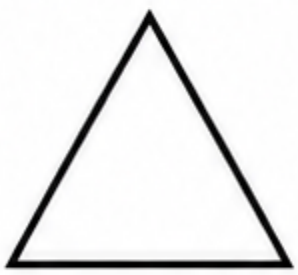	_____		
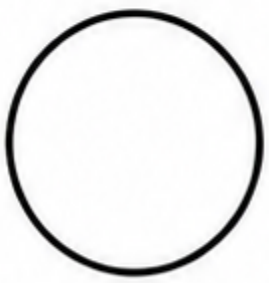	_____		
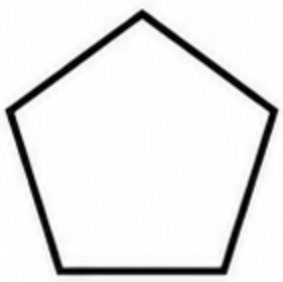	_____		