Name: _____

YEAR 1 MATHS

Date: _____

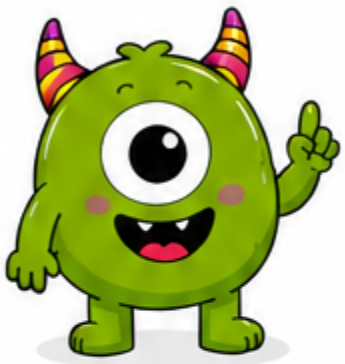

FULL or EMPTY?

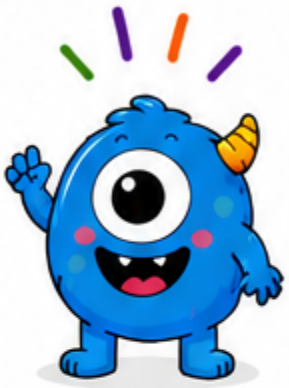

★ Circle the full object.

1

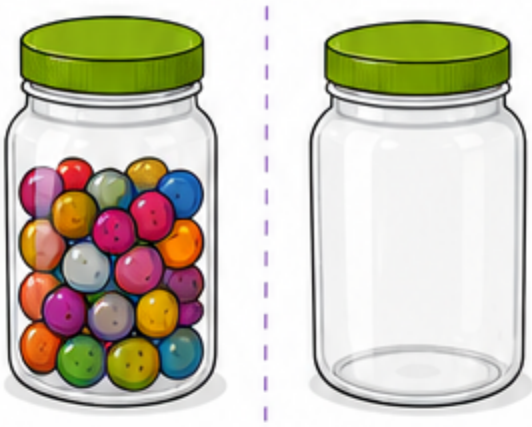

2

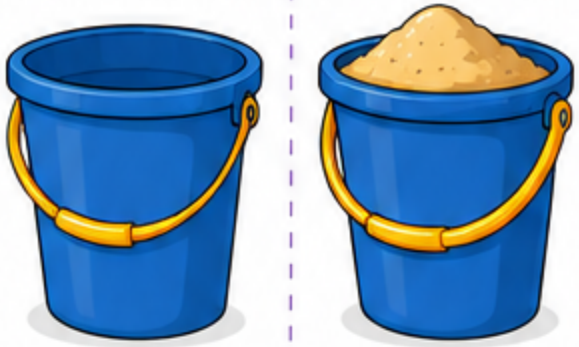

3

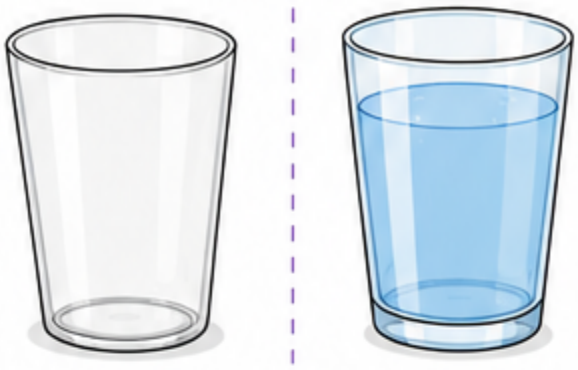

4

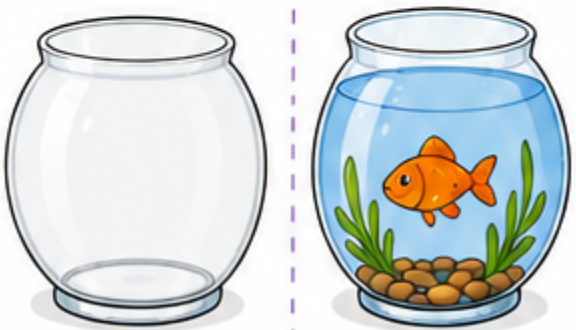

5

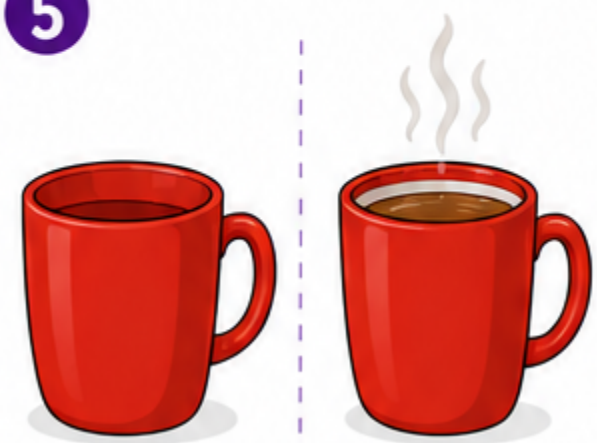

6

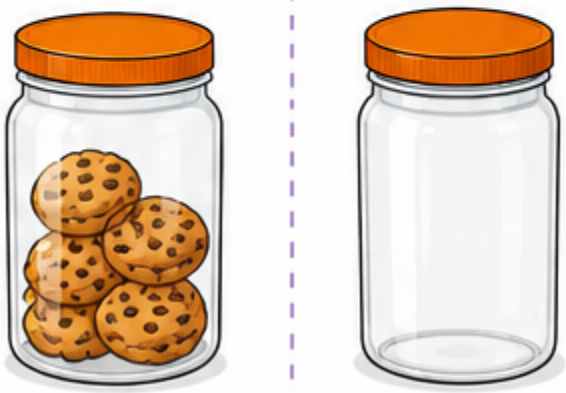

7

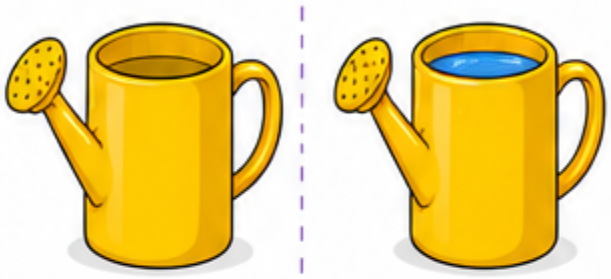

8

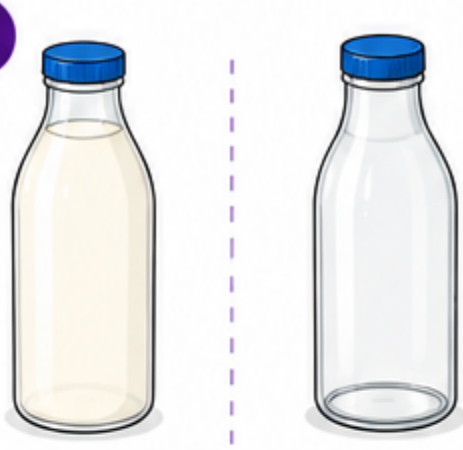

9

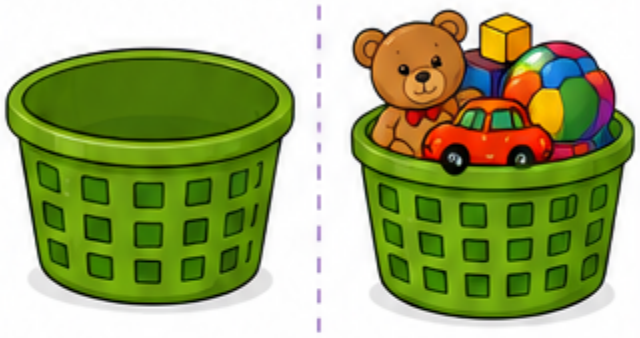

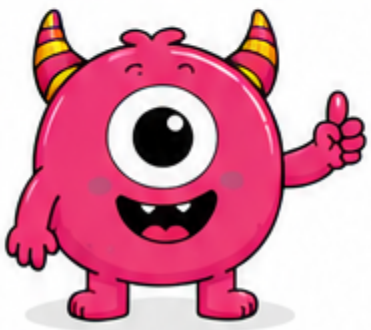

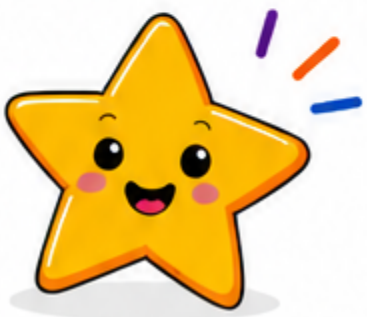

REMEMBER!

Full means there is something inside with no space at the top.

Empty means there is nothing inside.